3.

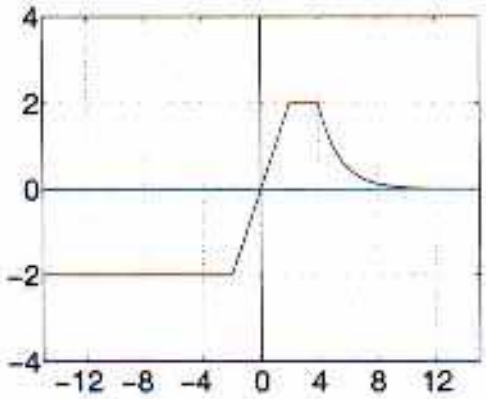

(6 points) A function $f(x)$ has the following graph.

a.

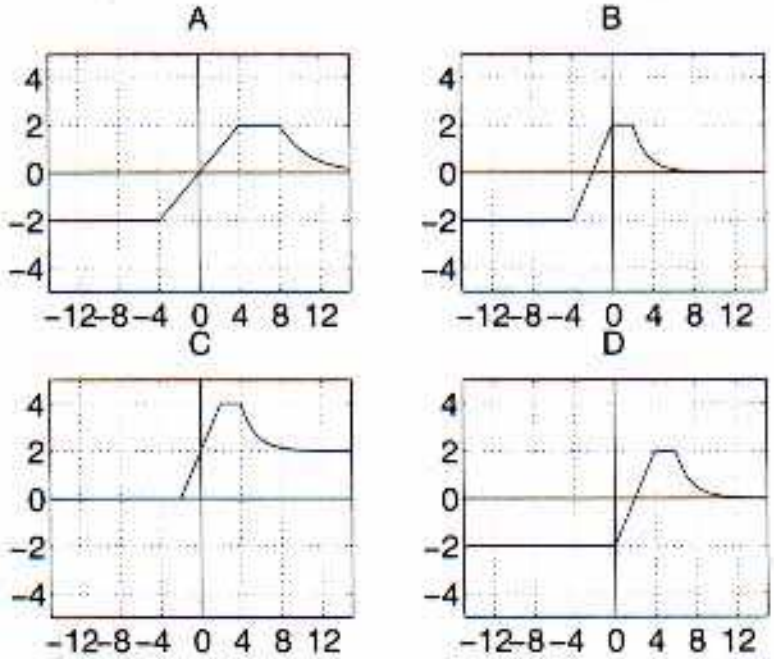

Of the four graphs given below, which is the graph of $f(x+2)$? B

b.

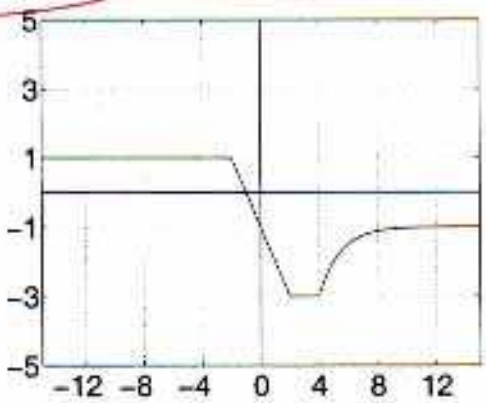

Write a formula in terms of f for the function whose graph is given in the figure below.

$y = -f(x) - 1$